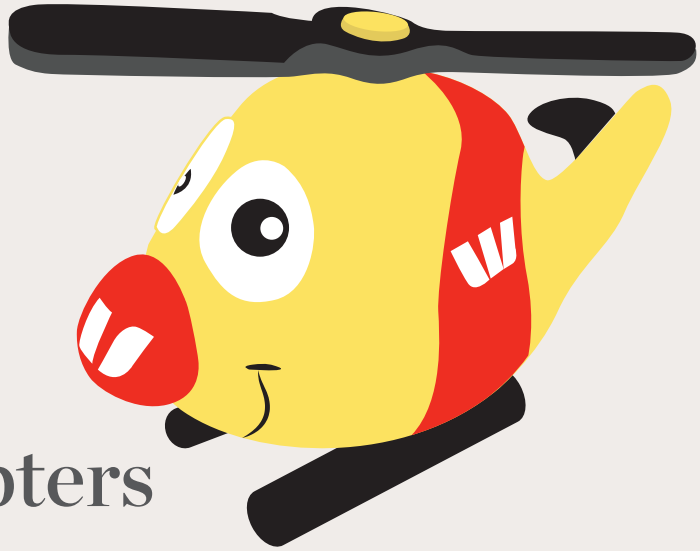

Maths

Count the helicopters

Time recommended: 30 minutes
Foundation Year

Strand:	Number and Algebra
Descriptor:	Number and Place Value
Subtilise small collections of objects (ACMNA003)	

Name: _____

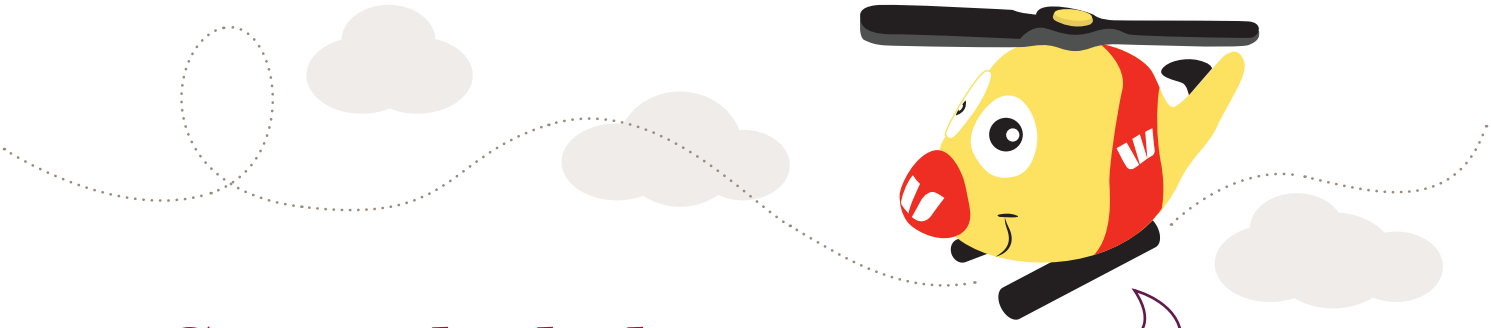

Count the helicopters

Count how many helicopters you can see in the rectangle and then colour in the correct number at the bottom of the page.

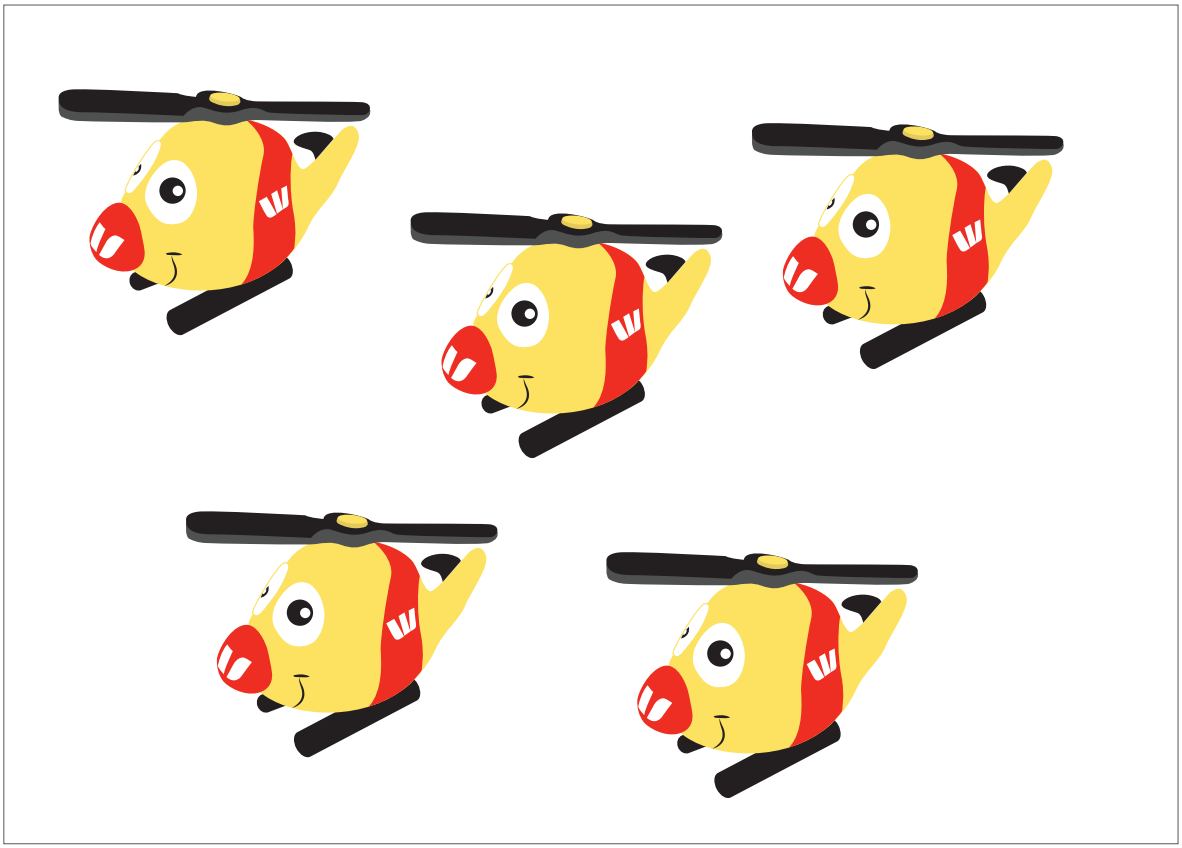

6 3 5 1

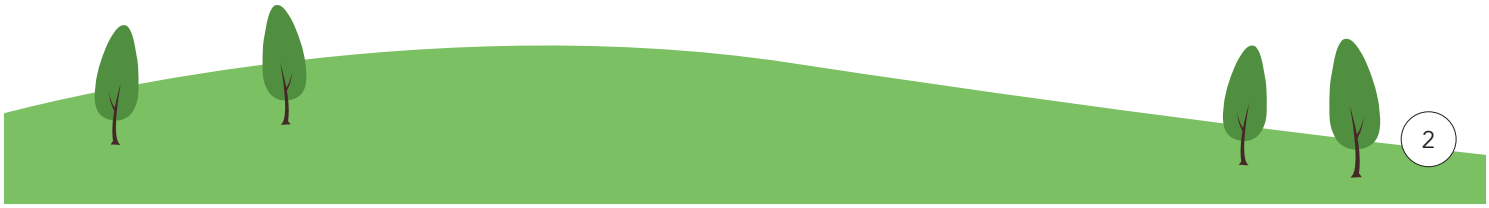